Name_____ Date _____

What is missing?

How many dots are missing from each domino? Draw them.

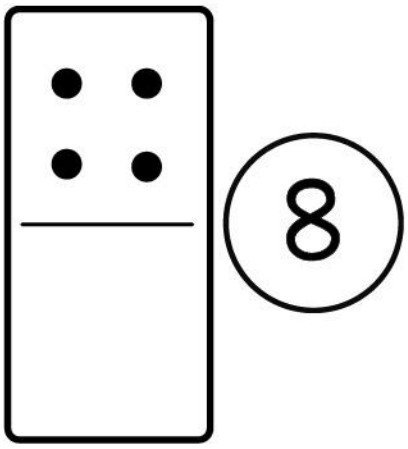

8

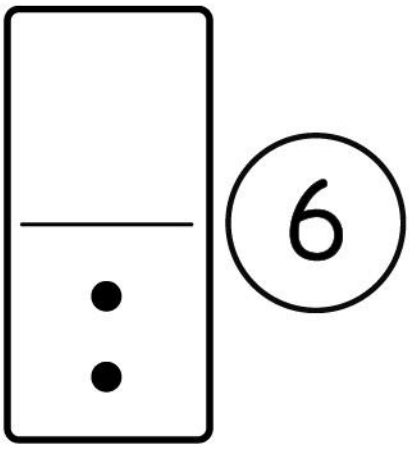

6

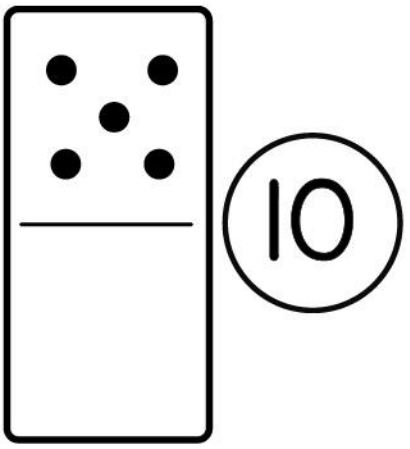

10

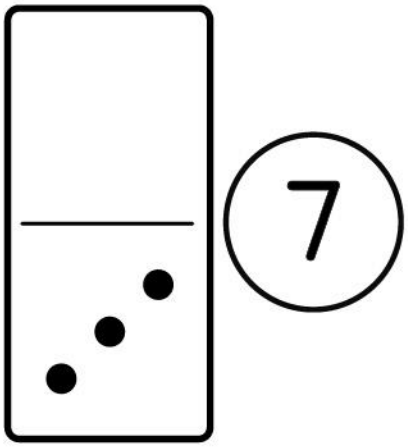

7

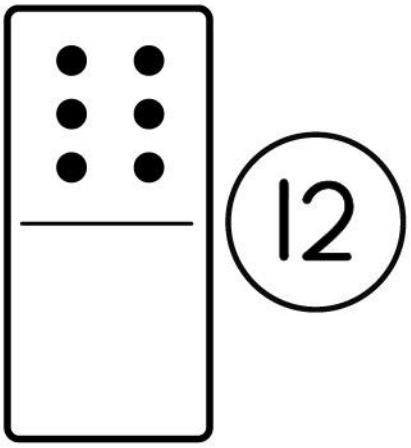

12

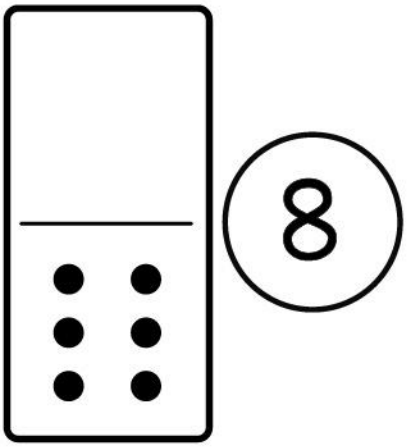

8

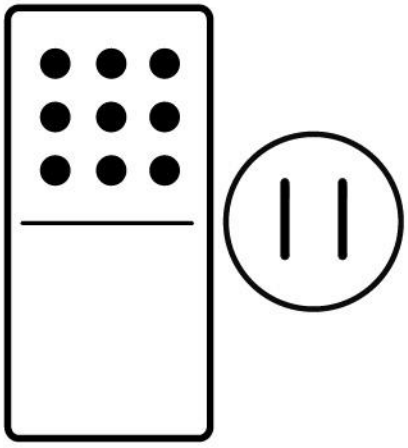

11

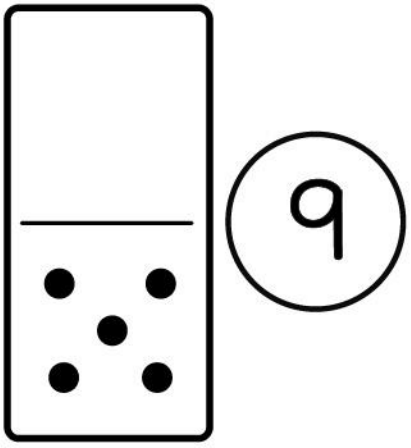

9

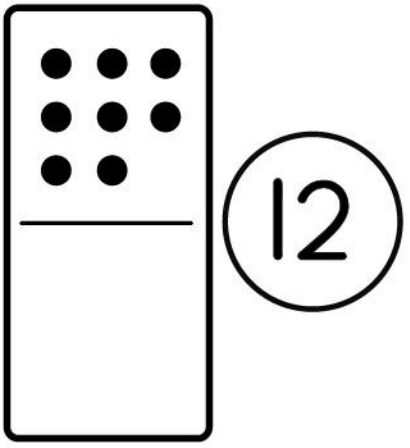

12